Grade 1 - Day #14 e-Learning Schedule

Self-Selected Reading 15 minutes	Select a book from home, the library, or their take home reading and read for 15 minutes independently or with an adult.

Reading/Phonics	Complete pages 69 and 185

Writing/Spelling/Language	Write 2 sentences about a great friend or classmate. Tell what makes him or her a great friend.

Math	Complete R14.2 and P14.2

Time spent on eLearning today: _____ **minutes**

Parent Signature: _____

Name _____

Beginning, Middle and Ending m Sound

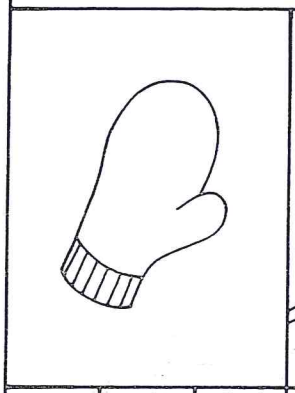

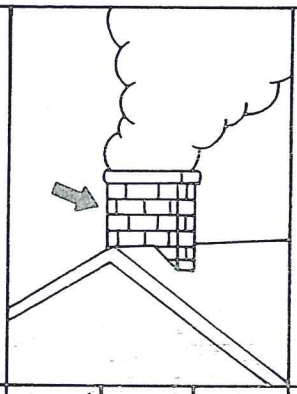

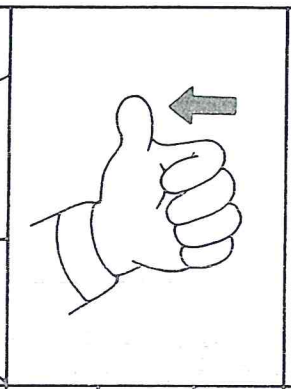

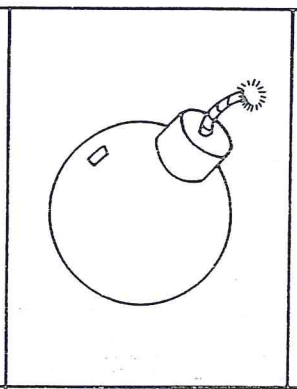

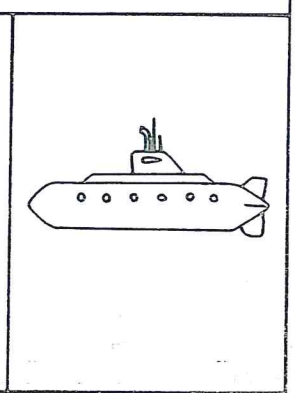

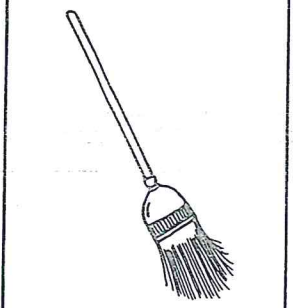

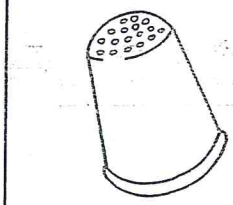

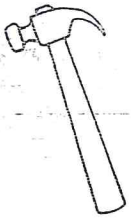

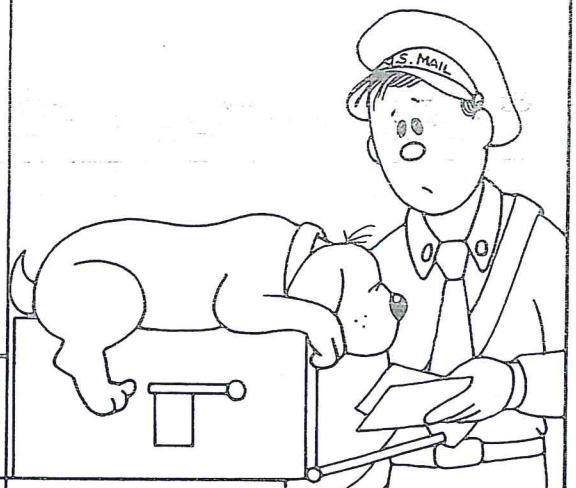

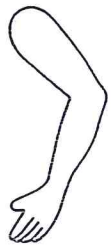

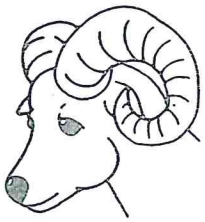

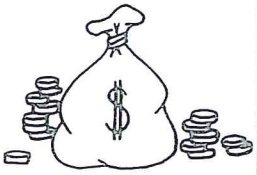

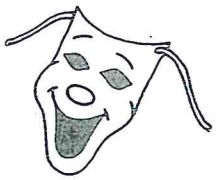

Name each picture. Decide if the m sound is at the beginning, middle or end of the name. Color the correct block below each picture to show where the m sound is located in the name. Color the pictures.

m	m	m	m	m	m	m	m	m	m	m	m	m	m	m

m	m	m	m	m	m	m	m	m

m	m	m	m	m	m	m	m	m	m	m	m

© Carson-Dellosa Publ. CD-0944

Name_____

Short Vowels a and e

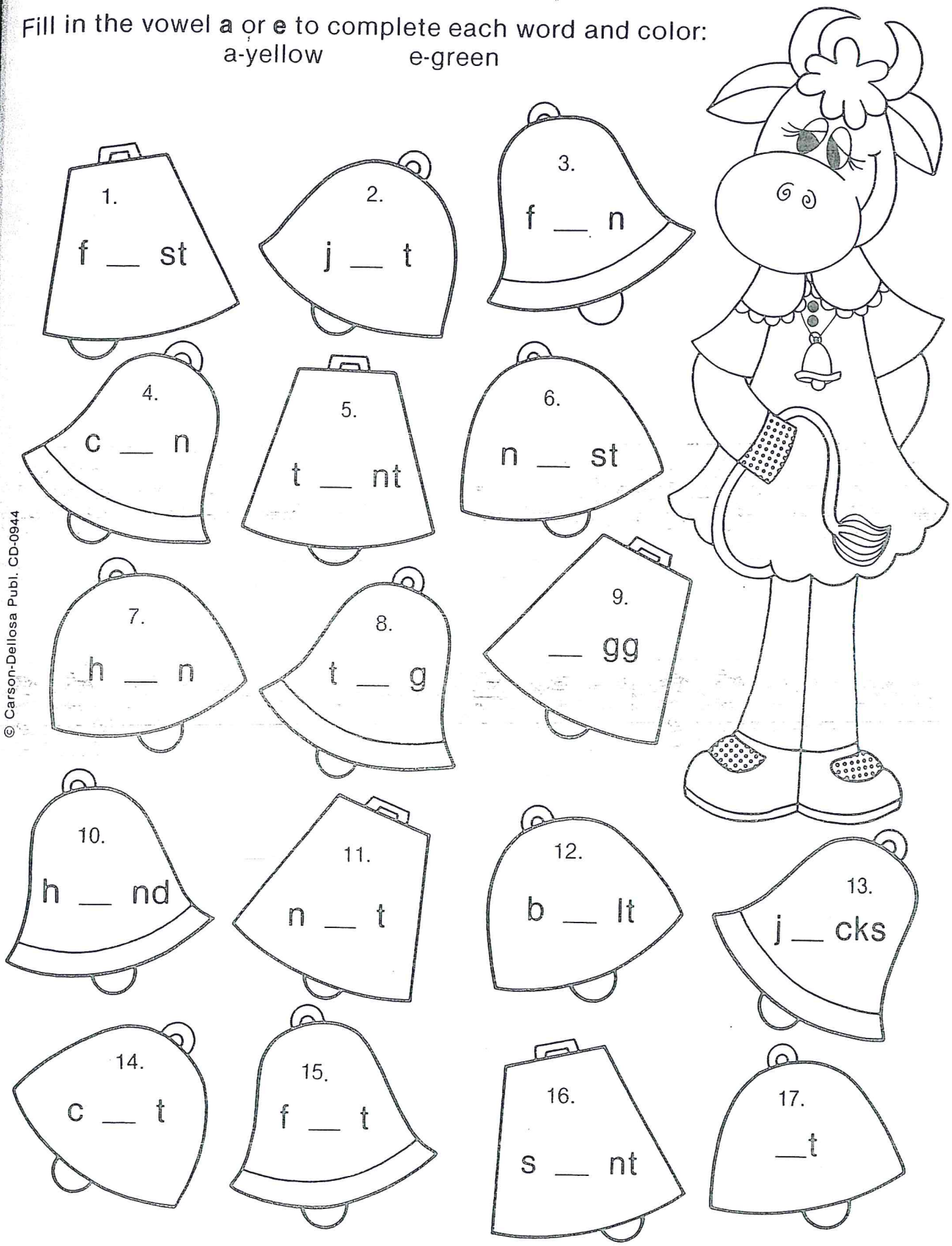

Fill in the vowel **a** or **e** to complete each word and color:
a-yellow e-green

© Carson-Dellosa Publ. CD-0944

Writing Paper | © Copyright AllKidsNetwork.com | www.allkidsnetwork.com

Name _____

Reteaching
14-2

Using Data from Picture Graphs

You can use information in picture graphs to answer questions.

Each party hat stands for 1 vote.

10 children voted.

Favorite Party Hat						
Stripes						
Polka Dots						

How many children voted for the hat with stripes? 4

How many children voted for the hat with polka dots? 6

How many more children voted for hats with dots than stripes?

2

Favorite Club						
Science						
Art						

1. How many children in all voted for a favorite club? 11
2. How many children voted for Science Club? _____
3. How many fewer children voted for Art Club than the Science Club? _____
4. Which club got more votes? Science Art

Copyright © Pearson Education, Inc., or its affiliates. All Rights Reserved.

Name _____

Practice
14-2

Using Data from Picture Graphs

Use the graph to answer the questions.

Favorite Seasons						
Summer						
Fall						
Winter						
Spring						

1. How many children chose winter? _____

2. How many fewer children chose Winter than Spring? _____

3. Which season did 4 children choose? _____

Number Sense

4. How many more children chose summer than spring?

   Ⓐ 11
   Ⓑ 6
   Ⓒ 5
   Ⓓ 1

Reasoning

5. How many children voted in all?

   Ⓐ 6
   Ⓑ 14
   Ⓒ 18
   Ⓓ 20

Copyright © Pearson Education, Inc., or its affiliates. All Rights Reserved.